4, 5, & 6

Count the pictures below and circle the correct answer.

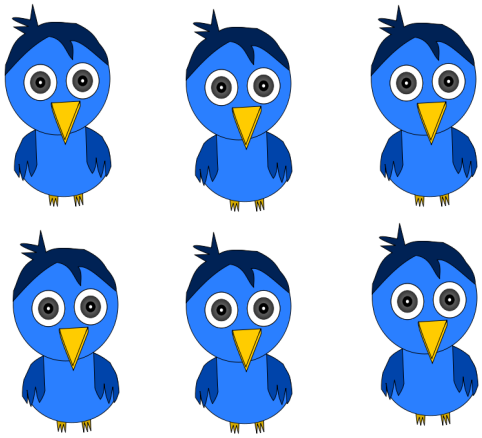

5 6 4

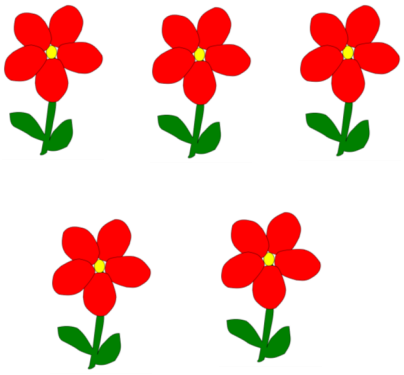

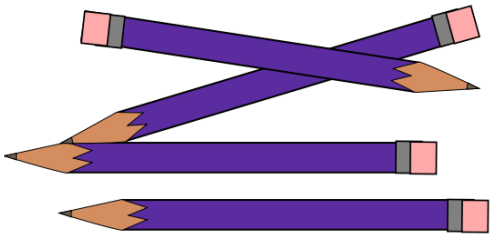

4 6 5

5 4 6

©Yvonne Crawford, 2012